Les compléments à 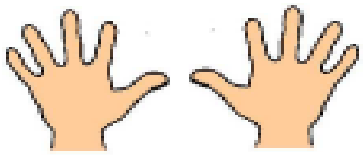

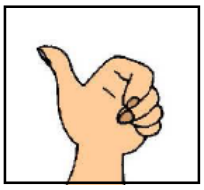 + 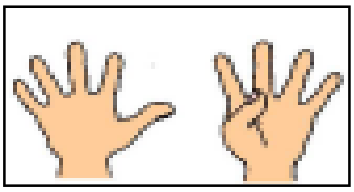 1+9=10

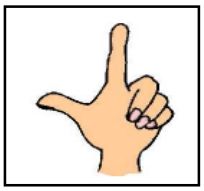 + 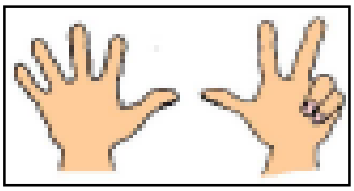 2+8=10

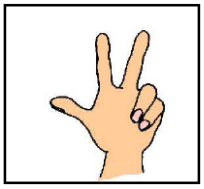 + 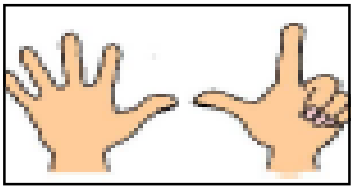 3+7=10

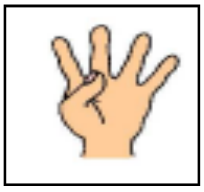 + 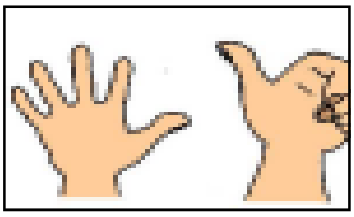 4+6=10

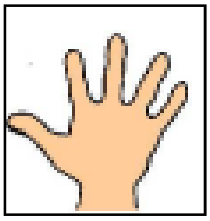 + 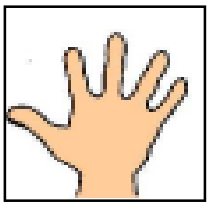 5+5=10

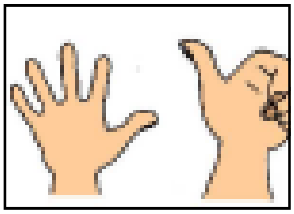 + 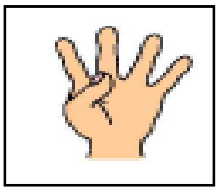 6+4=10

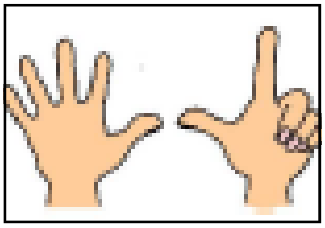 + 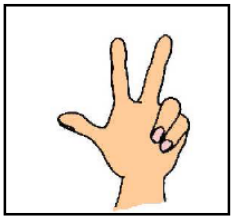 7+3=10

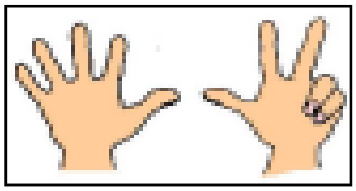 + 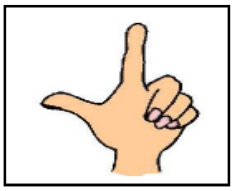 8+2=10

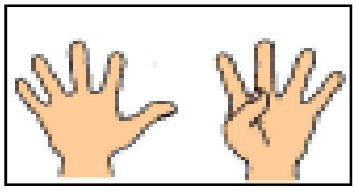 + 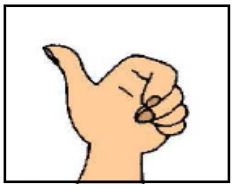 9+1=10